Naming Fractions Name:

Determine which letter best describes the shaded portion.

1)

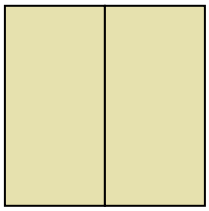

A. one half
B. two halves
C. one-fourth

2)

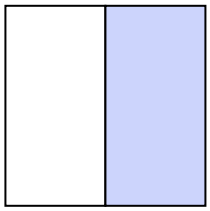

A. one half
B. one-fourth
C. three quarters

3)

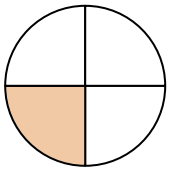

A. one quarter
B. two quarters
C. two halves

4)

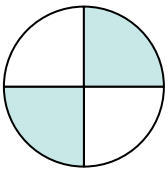

A. four-fourths
B. two halves
C. two-fourths

5)

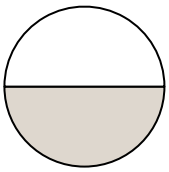

A. one half
B. three-fourths
C. one quarter

6)

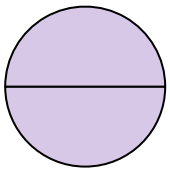

A. one half
B. two halves
C. two-fourths

7)

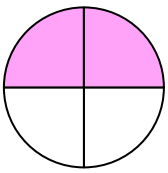

A. three quarters
B. two halves
C. two-fourths

8)

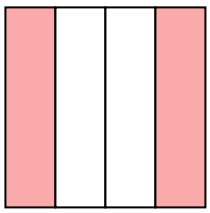

A. one quarter
B. two quarters
C. four quarters

9)

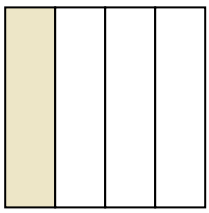

A. two halves
B. four-fourths
C. one quarter

10)

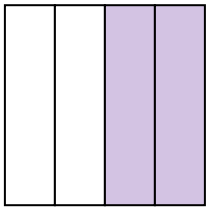

A. two halves
B. two quarters
C. one-fourth

11)

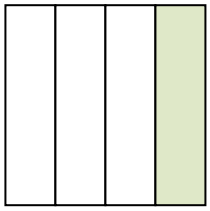

A. four quarters
B. one-fourth
C. two halves

12)

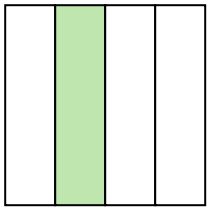

A. two quarters
B. one-fourth
C. three quarters

Answers

1. _____
2. _____
3. _____
4. _____
5. _____
6. _____
7. _____
8. _____
9. _____
10. _____
11. _____
12. _____

1-10	92	83	75	67	58	50	42	33	25	17
11-12	8	0								

Naming Fractions

Name: **Answer Key**

Determine which letter best describes the shaded portion.

1)

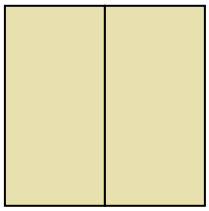

A. one half
B. two halves
C. one-fourth

2)

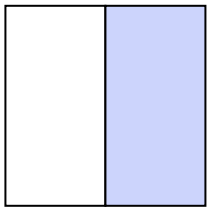

A. one half
B. one-fourth
C. three quarters

3)

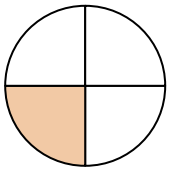

A. one quarter
B. two quarters
C. two halves

4)

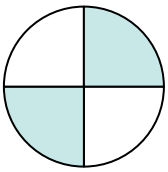

A. four-fourths
B. two halves
C. two-fourths

5)

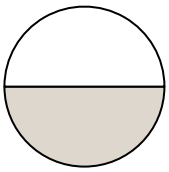

A. one half
B. three-fourths
C. one quarter

6)

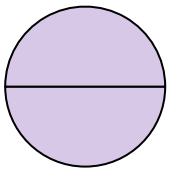

A. one half
B. two halves
C. two-fourths

7)

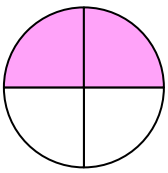

A. three quarters
B. two halves
C. two-fourths

8)

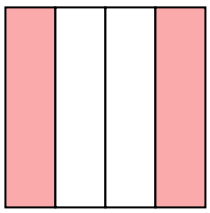

A. one quarter
B. two quarters
C. four quarters

9)

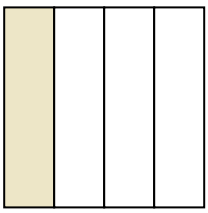

A. two halves
B. four-fourths
C. one quarter

10)

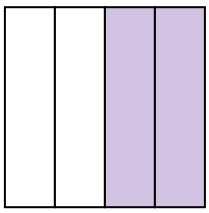

A. two halves
B. two quarters
C. one-fourth

11)

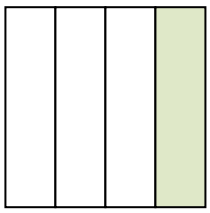

A. four quarters
B. one-fourth
C. two halves

12)

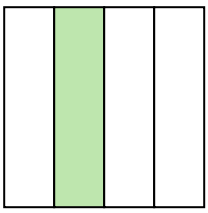

A. two quarters
B. one-fourth
C. three quarters

Answers

1. B
2. A
3. A
4. C
5. A
6. B
7. C
8. B
9. C
10. B
11. B
12. B

1-10	92	83	75	67	58	50	42	33	25	17
11-12	8	0								